L'addition posée – 3 Maths

1

	3	6
+	2	4
=	.	.

36 + 24 = ...

	.	.
+	.	.
=	.	.

47 + 15 = ...

	.	.
+	.	.
=	.	.

59 + 25 = ...

	.	.
+	.	.
=	.	.

28 + 35 = ...

L'addition posée – 4 Maths

1

	4	5
+	2	6
=	.	.

45 + 26 = ...

	.	.
+	.	.
=	.	.

38 + 55 = ...

	.	.
+	.	.
=	.	.

64 + 35 = ...

	.	.
	.	.
+	.	.
=	.	.

18 + 4 + 39 = ...

	.	.
	.	.
+	.	.
=	.	.

45 + 28 + 9 = ...

	.	.
	.	.
+	.	.
=	.	.

7 + 29 + 41 = ...